Deepen it – Partitioning 14

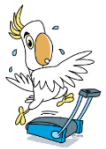

In a bag there are blue and red balls.

There are 14 balls altogether.

How many of each colour could there be?

Find all the different ways to solve the problem. Convince Colin by representing your thinking.

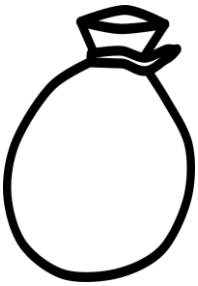

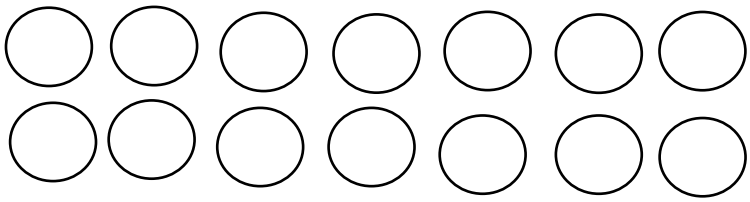

Blue balls Red balls

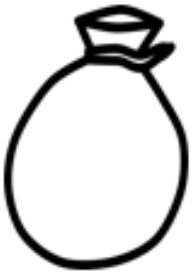

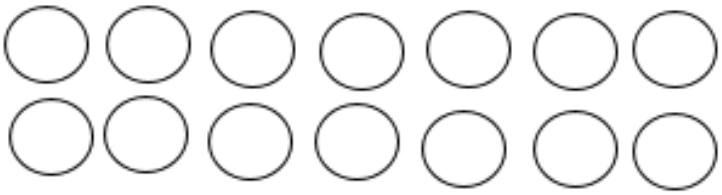

Blue balls Red balls

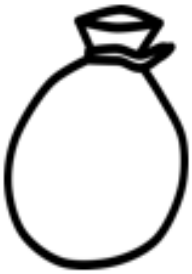

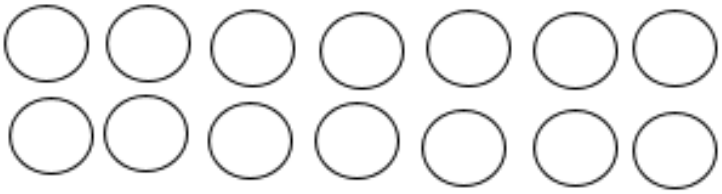

Blue balls Red balls

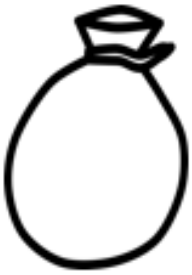

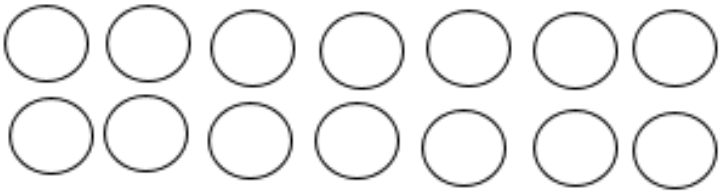

Blue balls Red balls